TED - Science Behind Optical Illusions

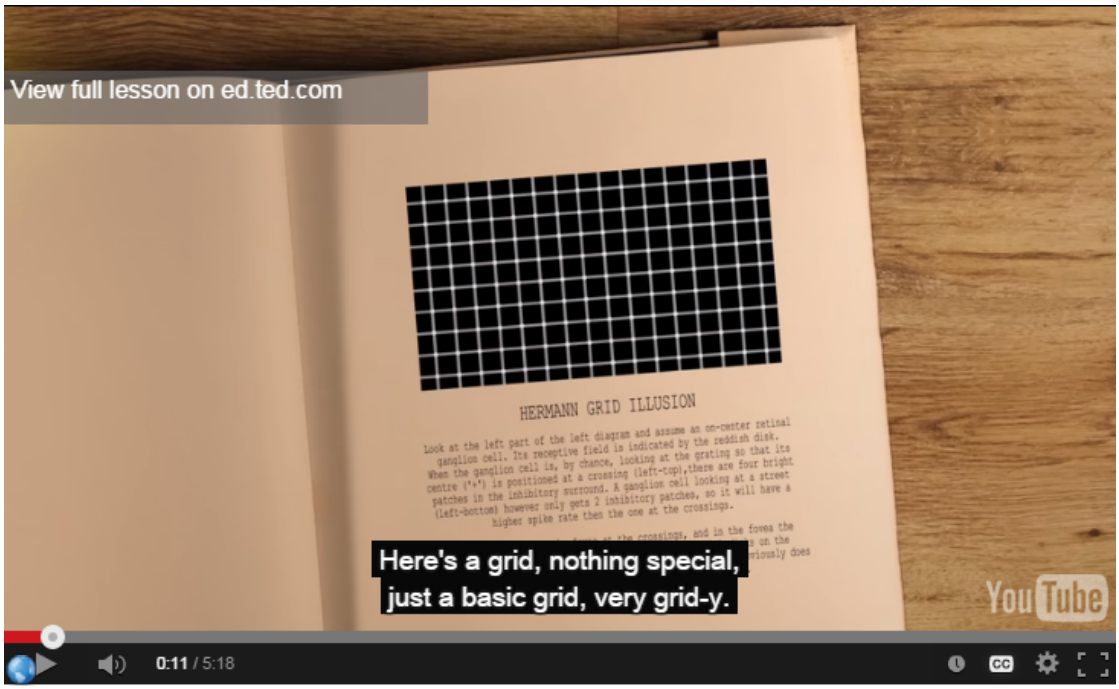

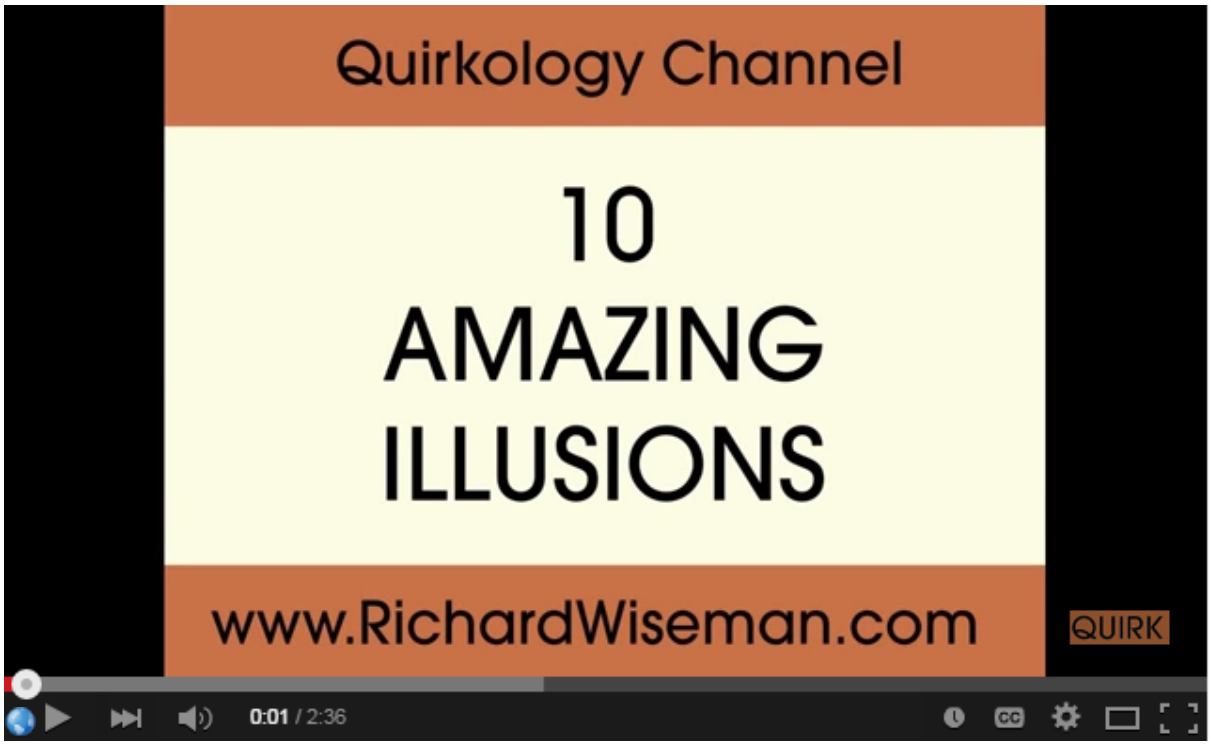
Quirkology Channel
10
AMAZING
ILLUSIONS
www.RichardWiseman.com
QUIRK
0:01 / 2:36

Impossible Figures...

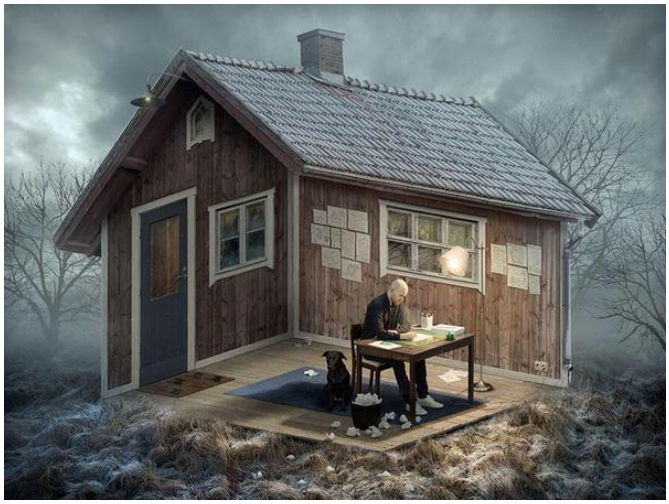

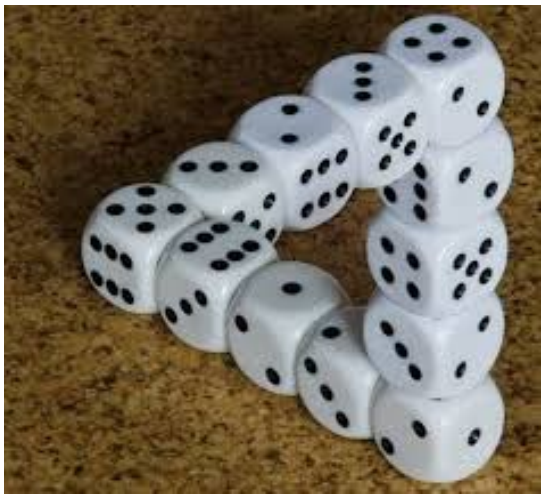

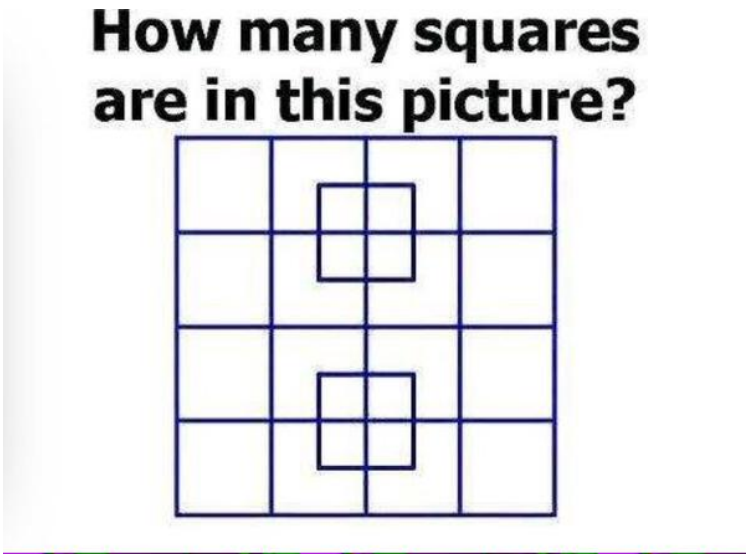
How many squares
are in this picture?

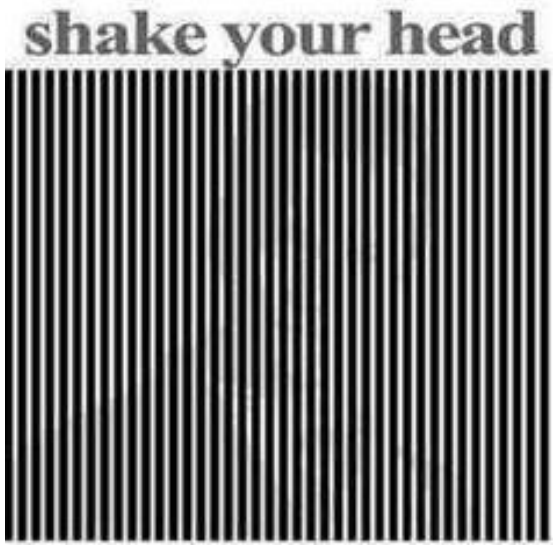
shake your head

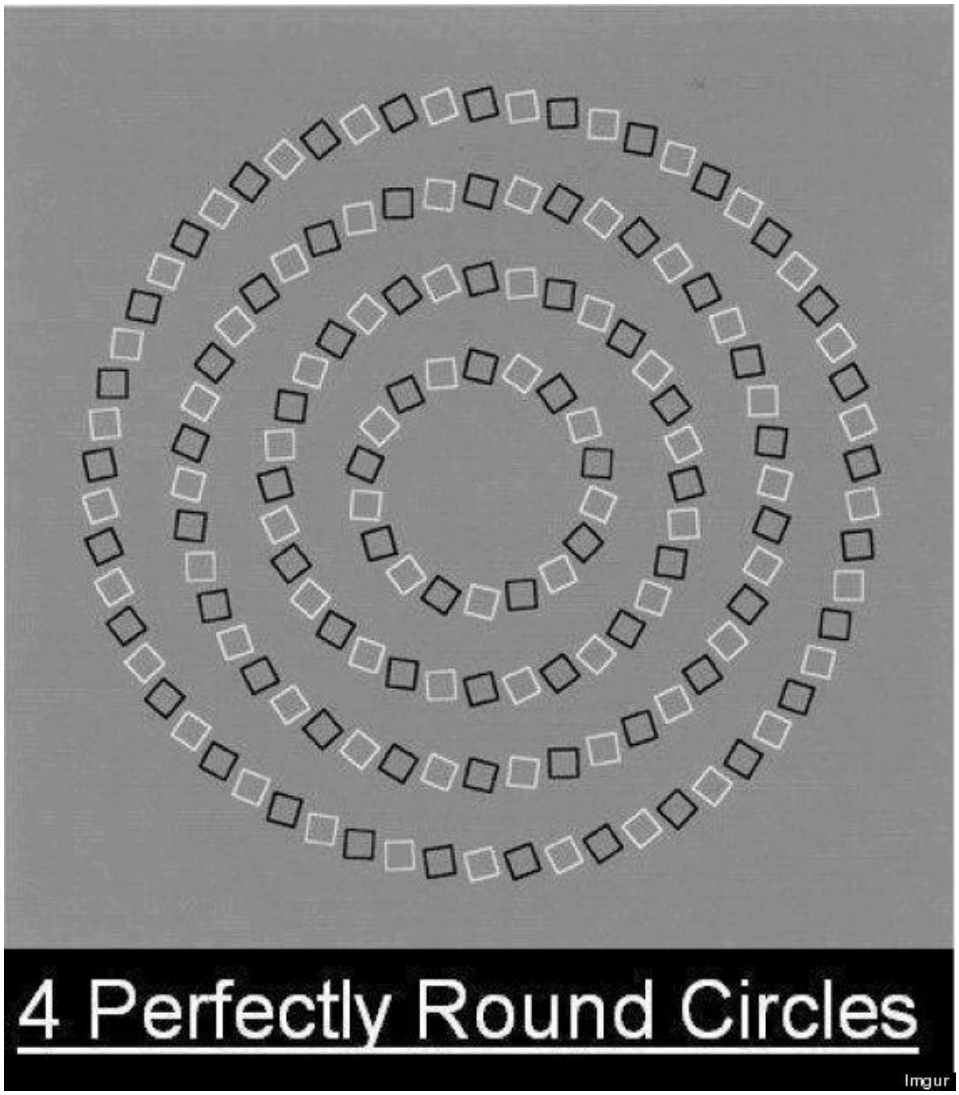
4 Perfectly Round Circles
Imgur

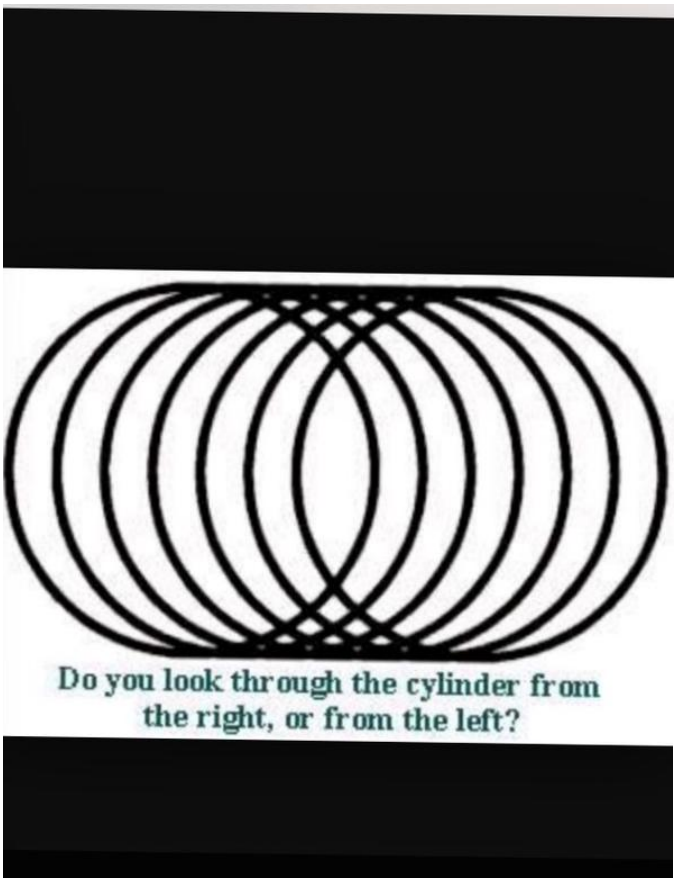
Do you look through the cylinder from
the right, or from the left?

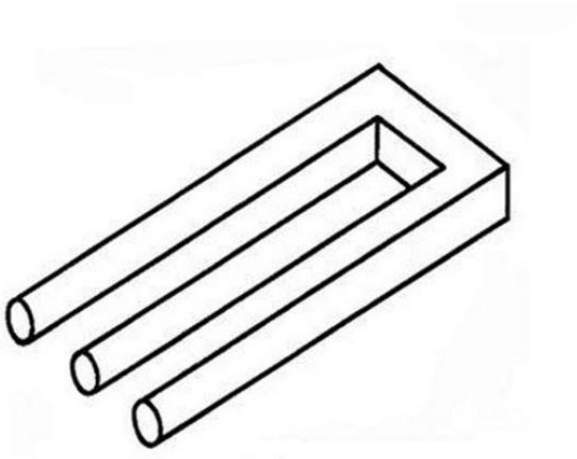

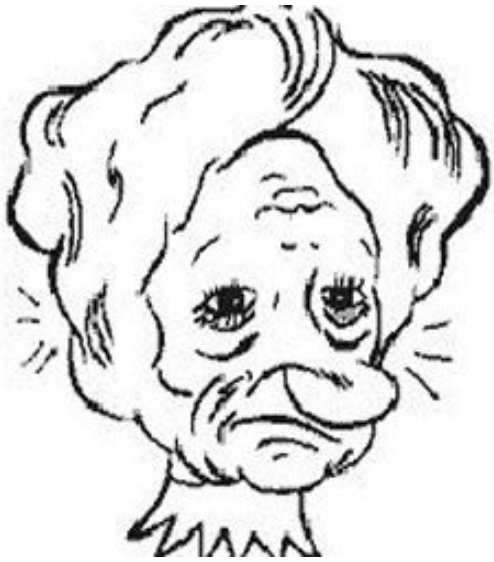

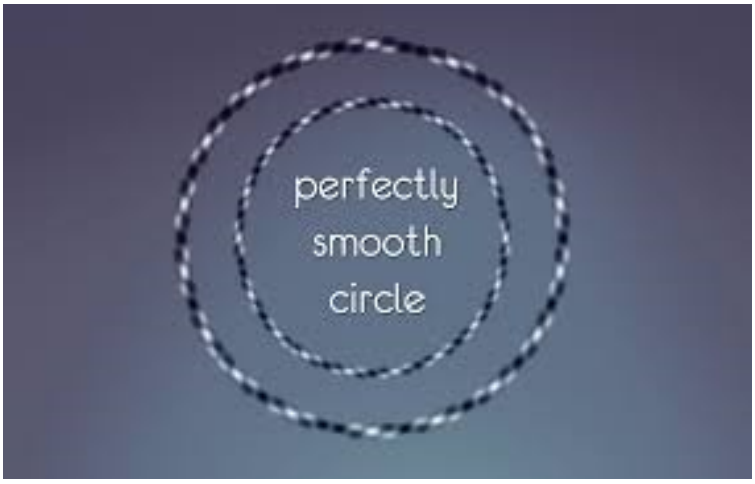

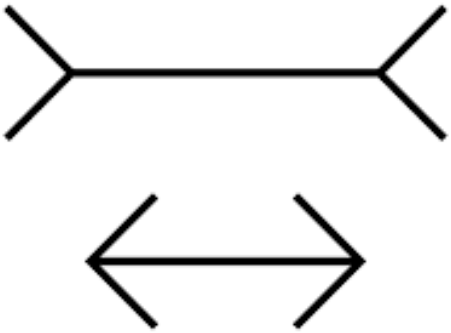

The top line appears longer than the bottom one but is actually the same length.

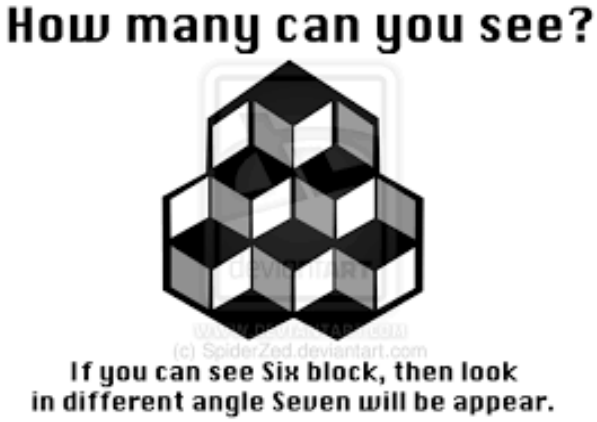

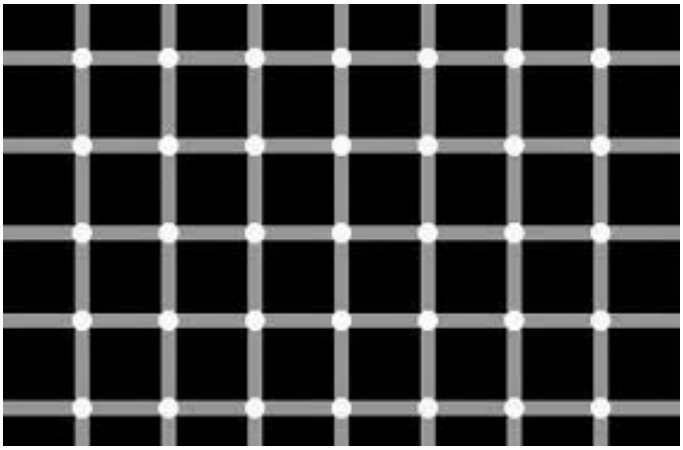

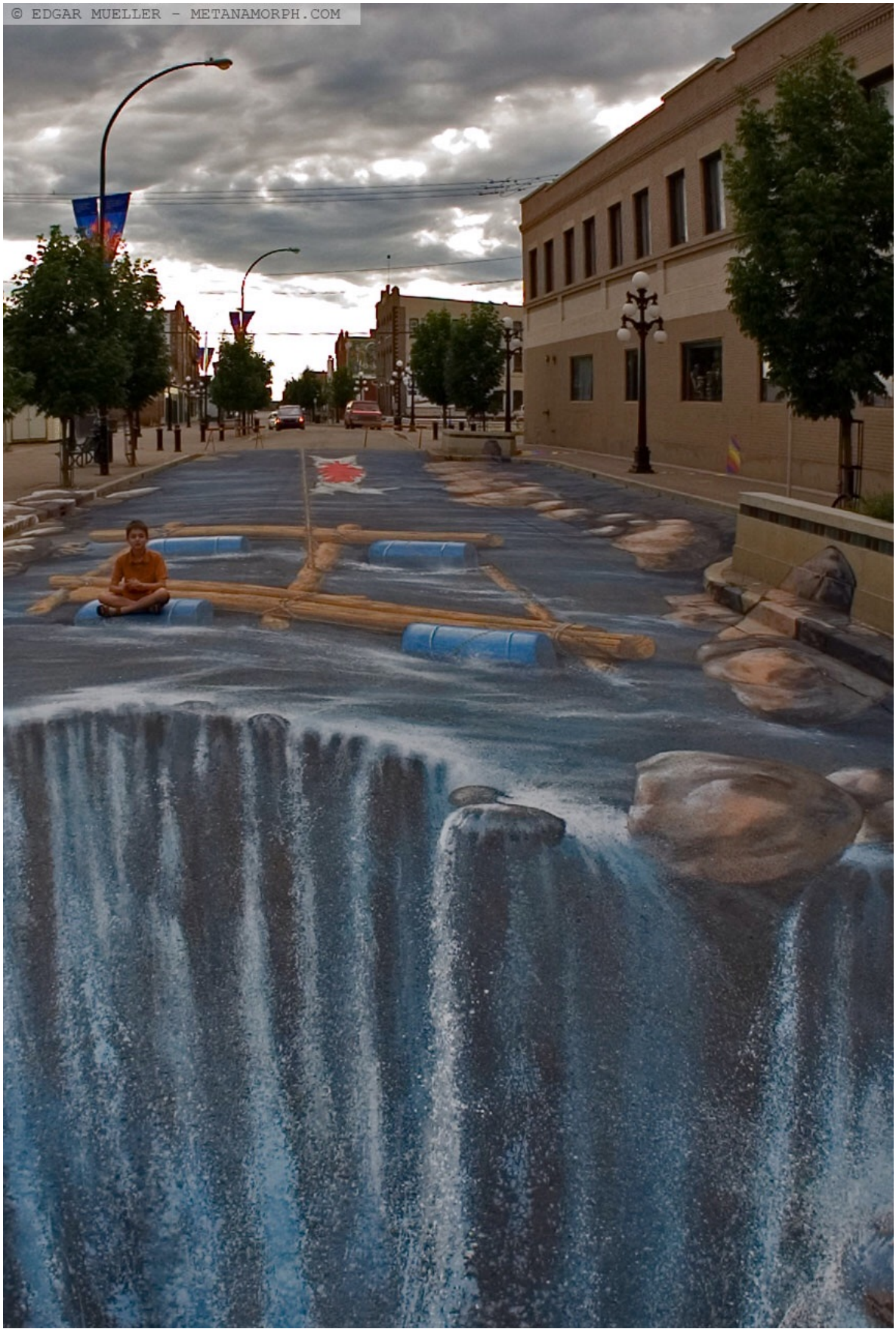
© EDGAR MUELLER - METANAMORPH.COM

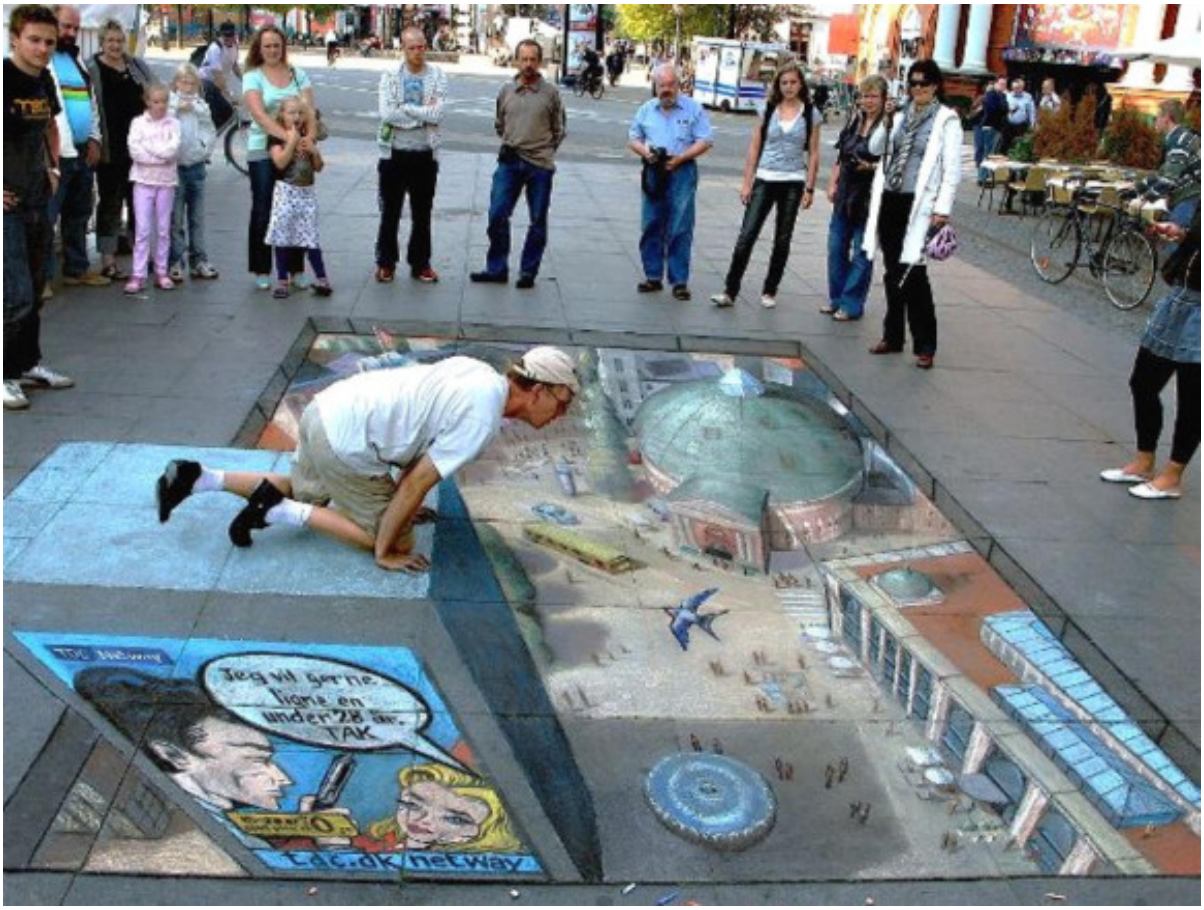
Jeg vil gerne
leje en
under 28 år.
TAK
tdc.dk/netway

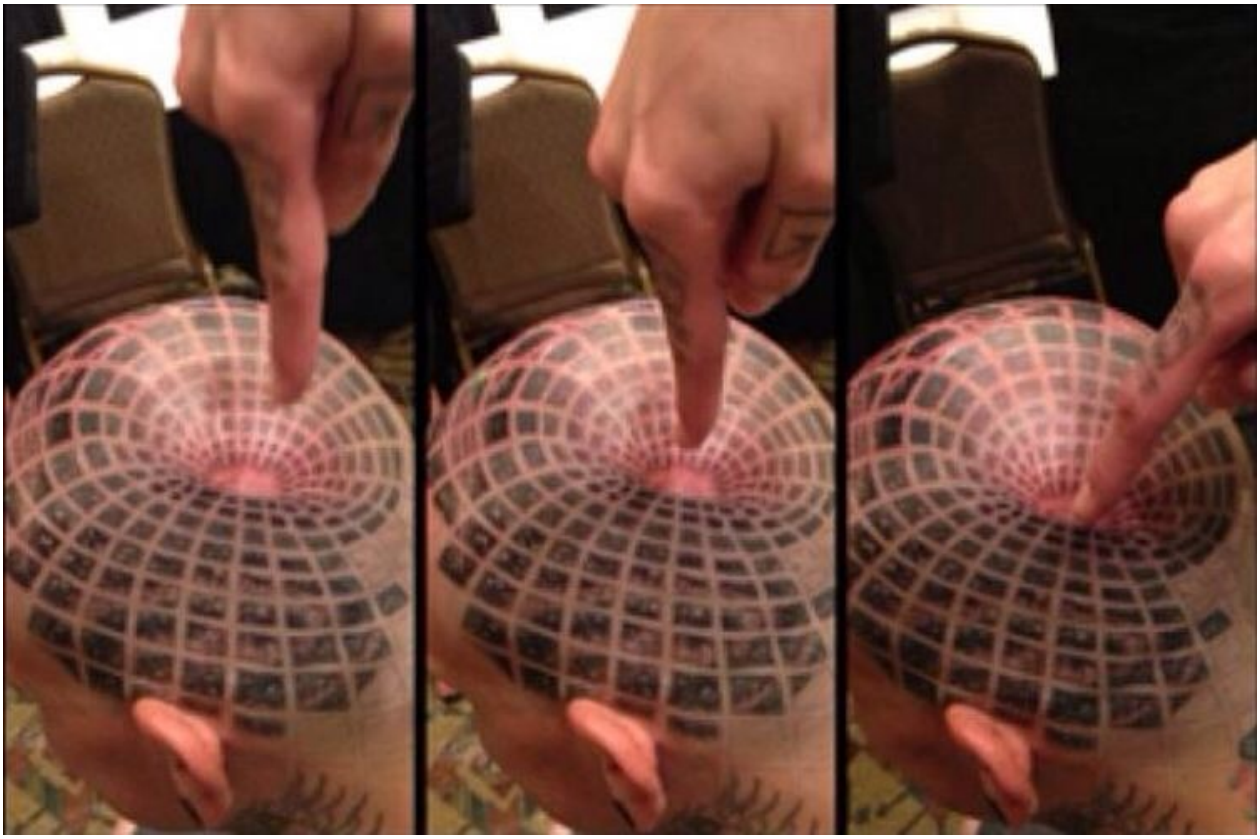

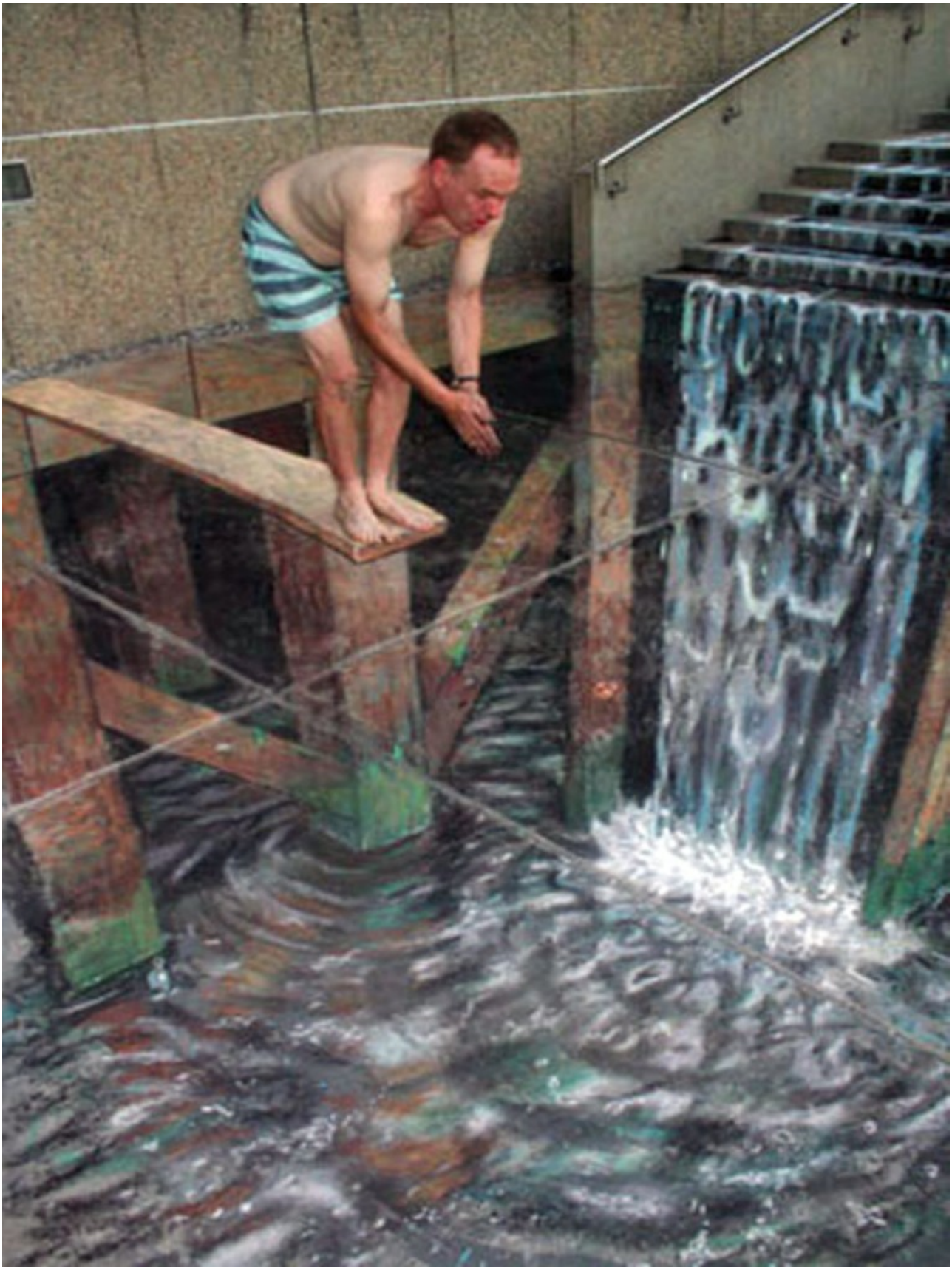

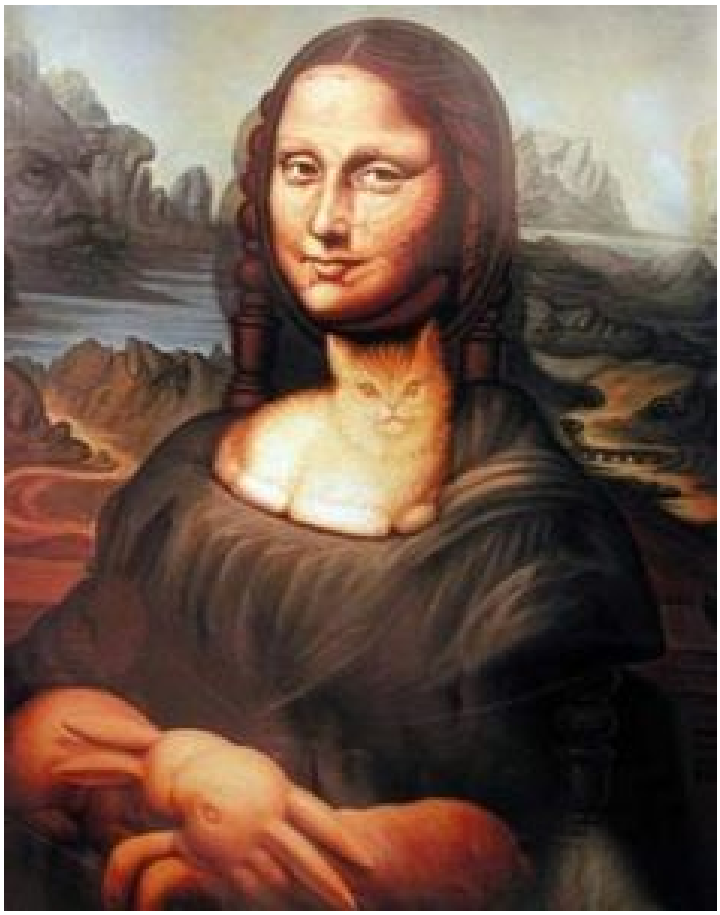

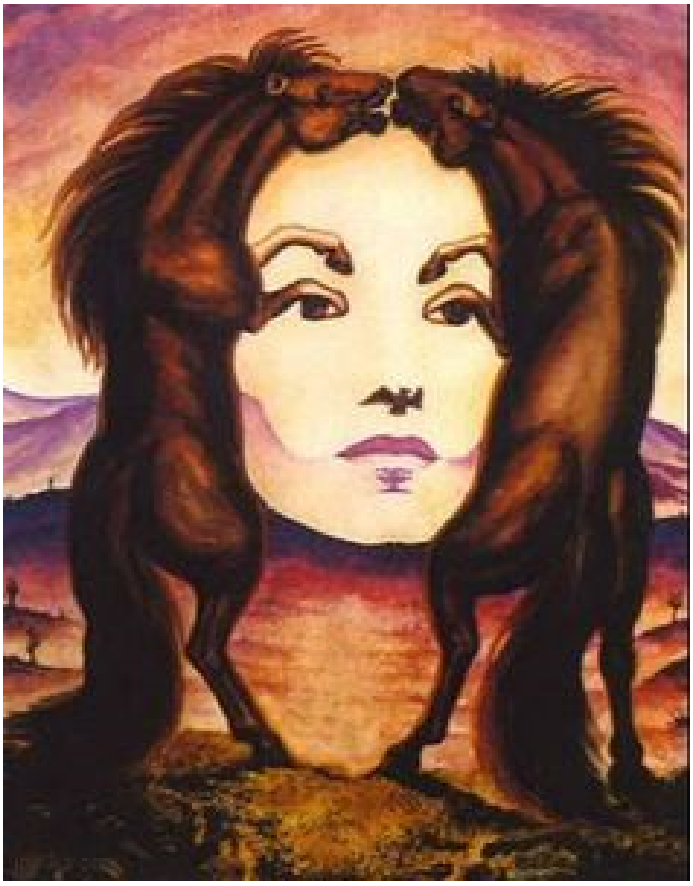

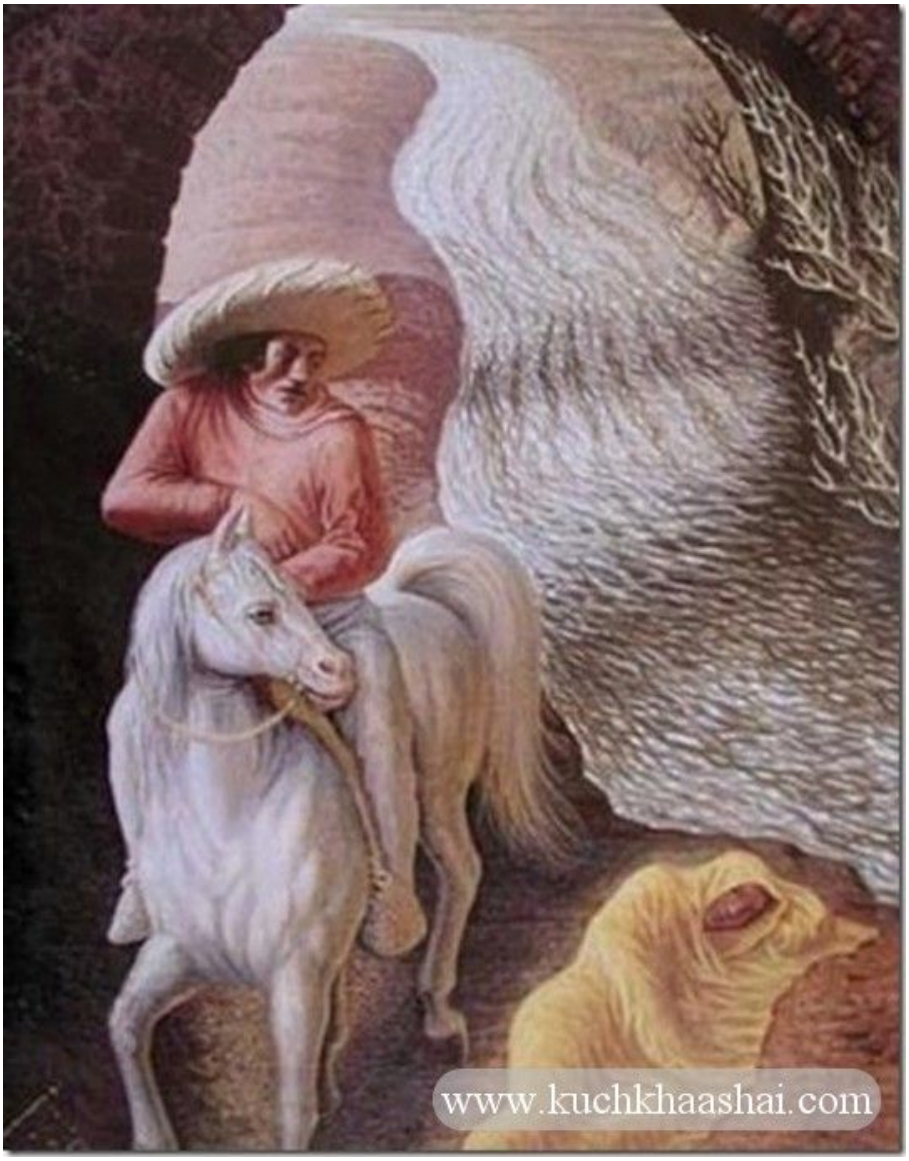
www.kuchkhaashai.com

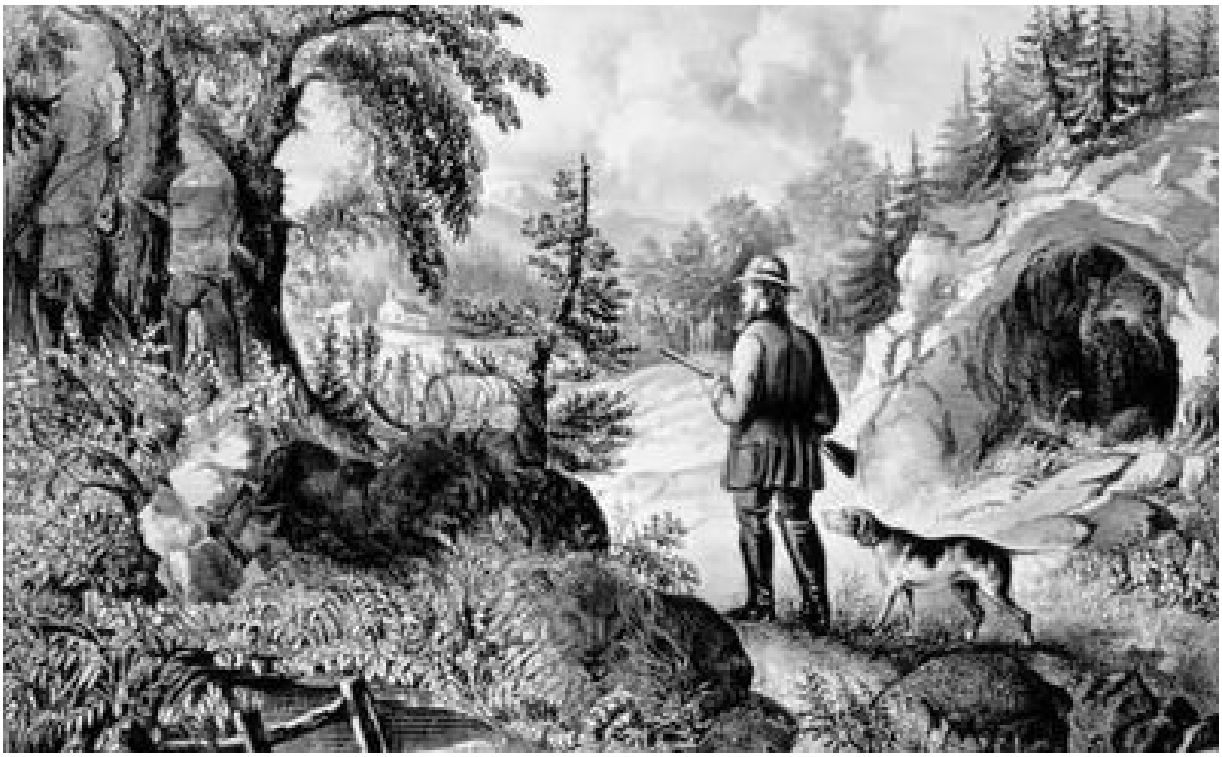

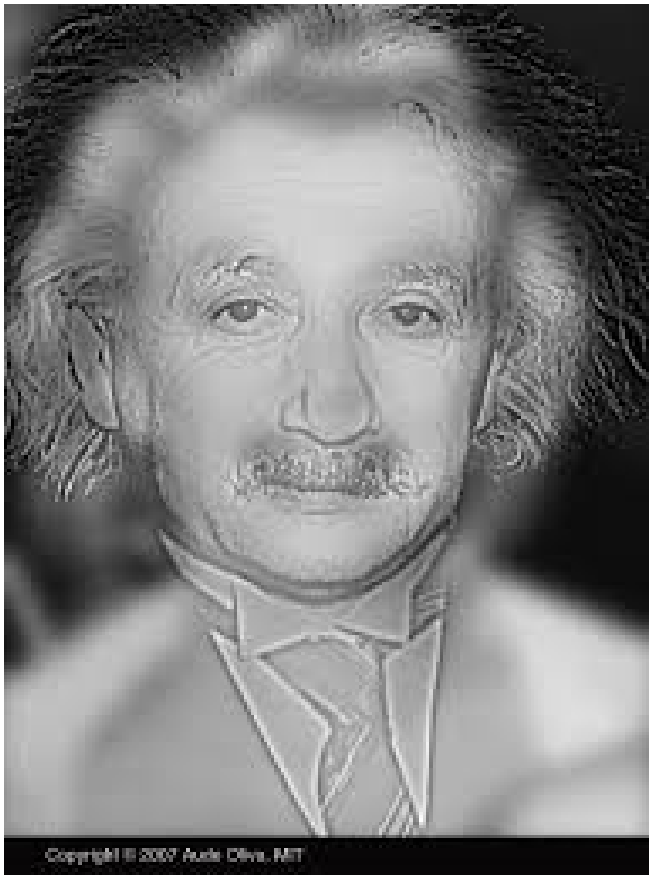
Copyright © 2007 Aude Oliva, MIT

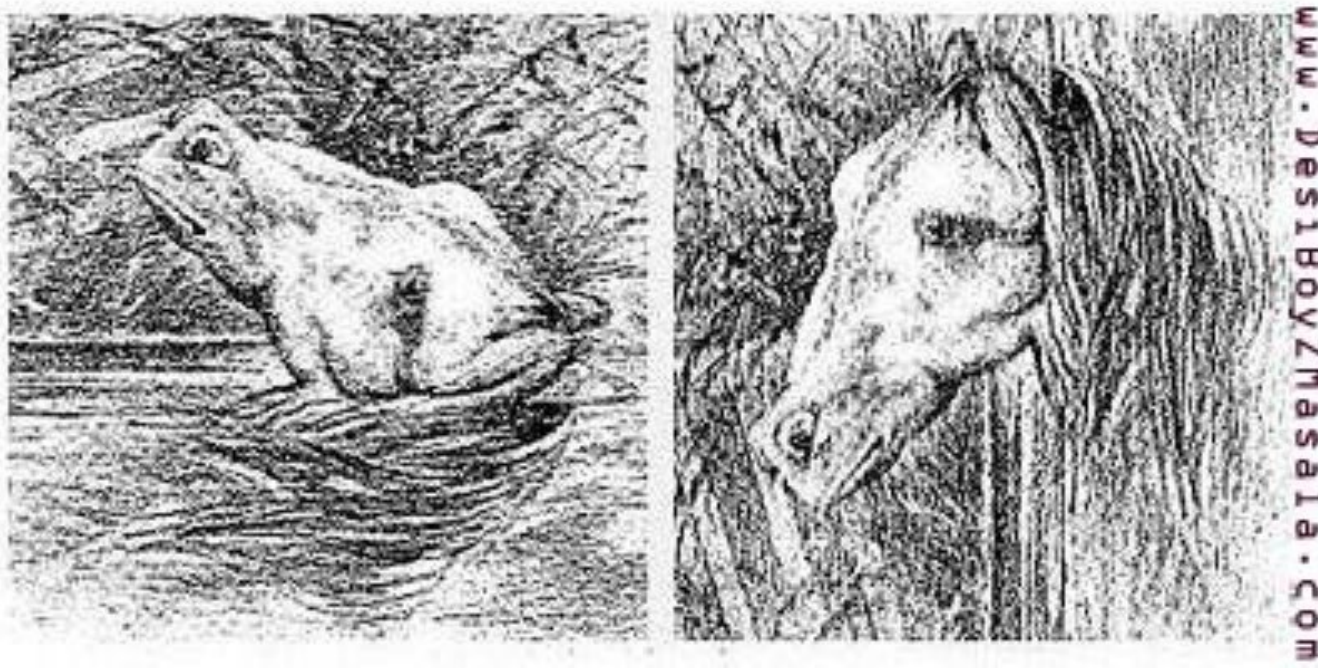

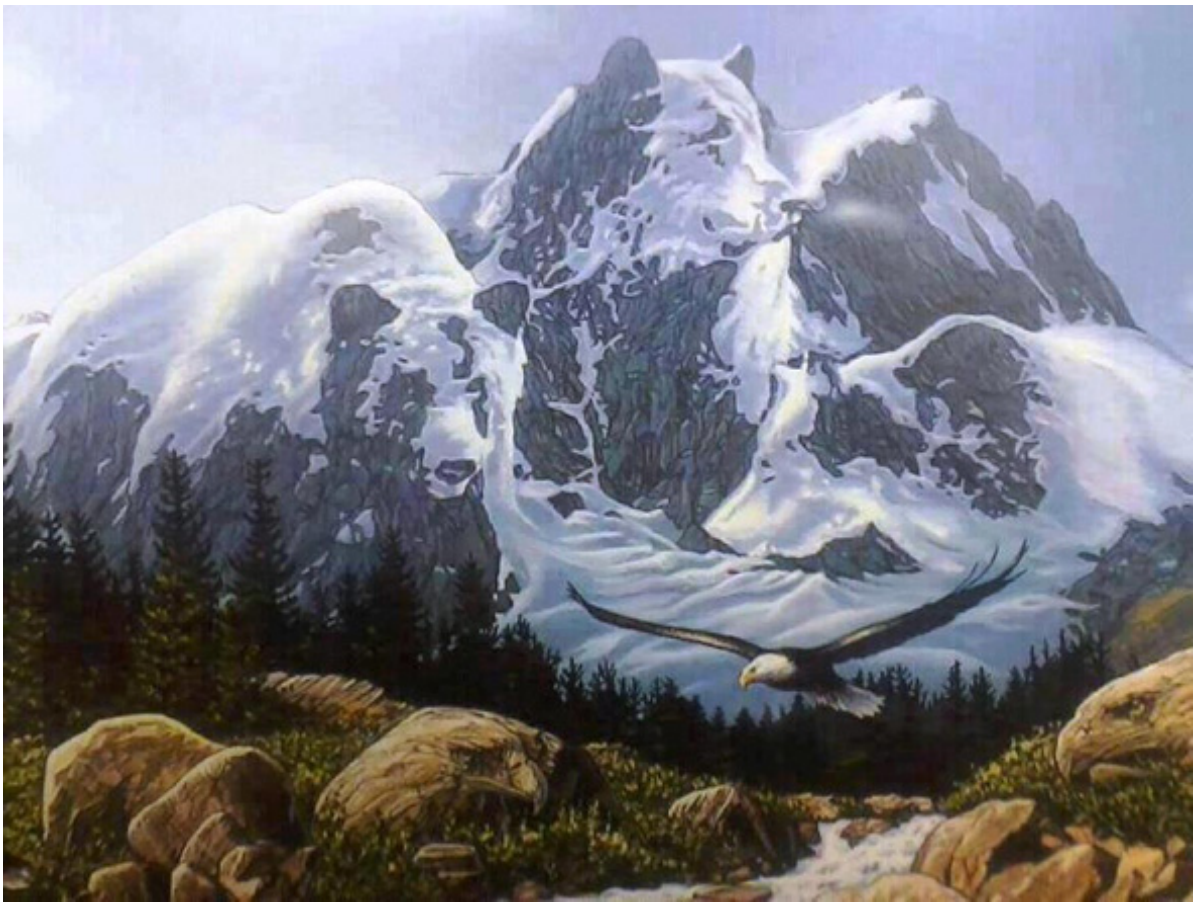

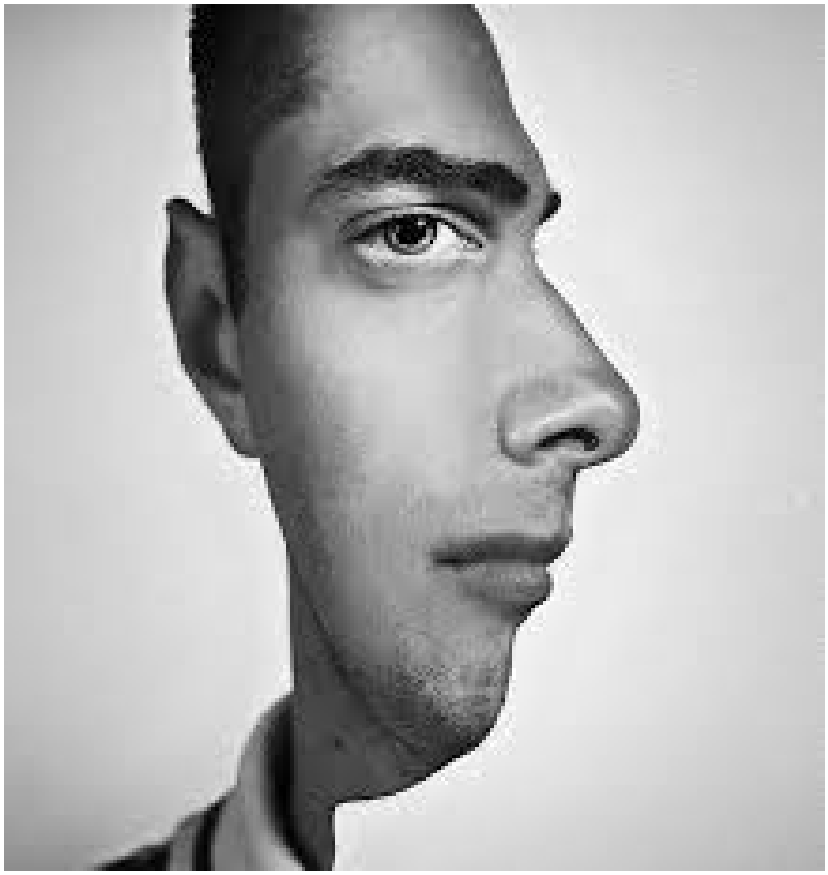

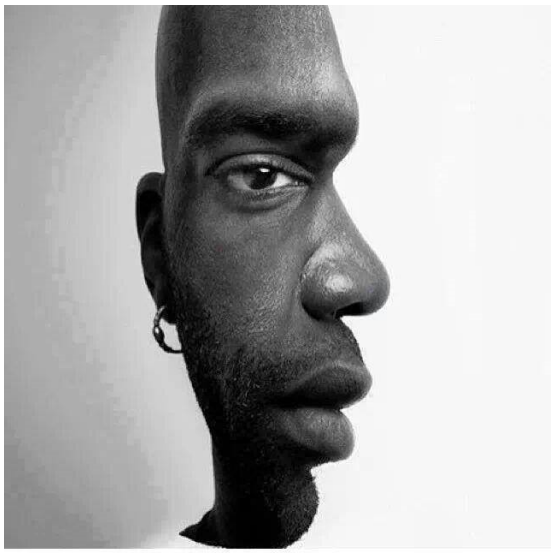

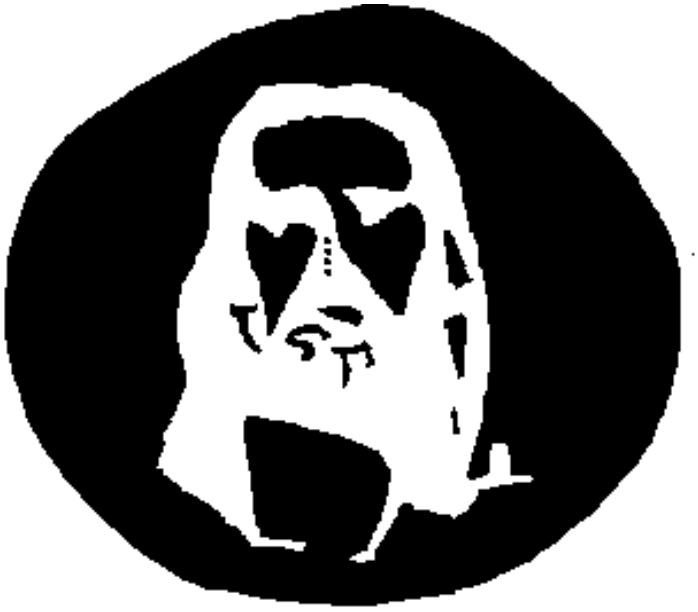

Horse or Frog ?
Turn the picture sideways and you decide.

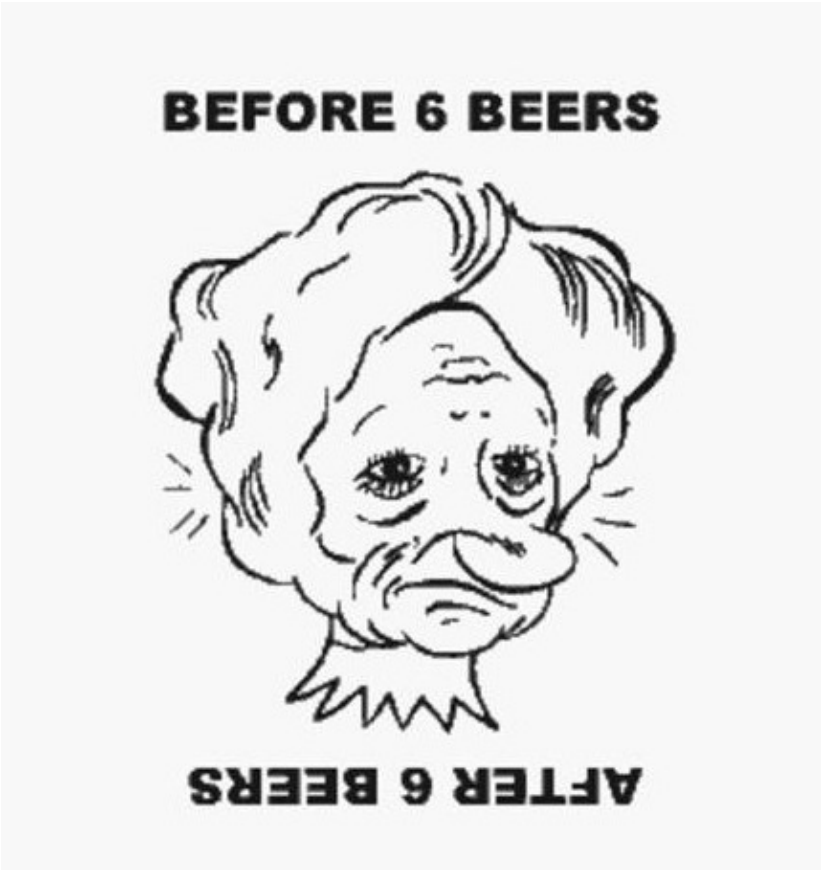

CONCENTRATE ON THE FOUR DOTS IN THE MIDDLE
OF THE PICTURE FOR ABOUT 30 SECONDS.

THEN CLOSE YOUR EYES AND TILT YOUR HEAD BACK.

KEEP THEM CLOSED. . YOU WILL SEE A CIRCLE OF LIGHT,
CONTINUE LOOKING AT THE CIRCLE...

WHAT DO YOU SEE?

AFTER 6 BEERS
BEFORE 6 BEERS

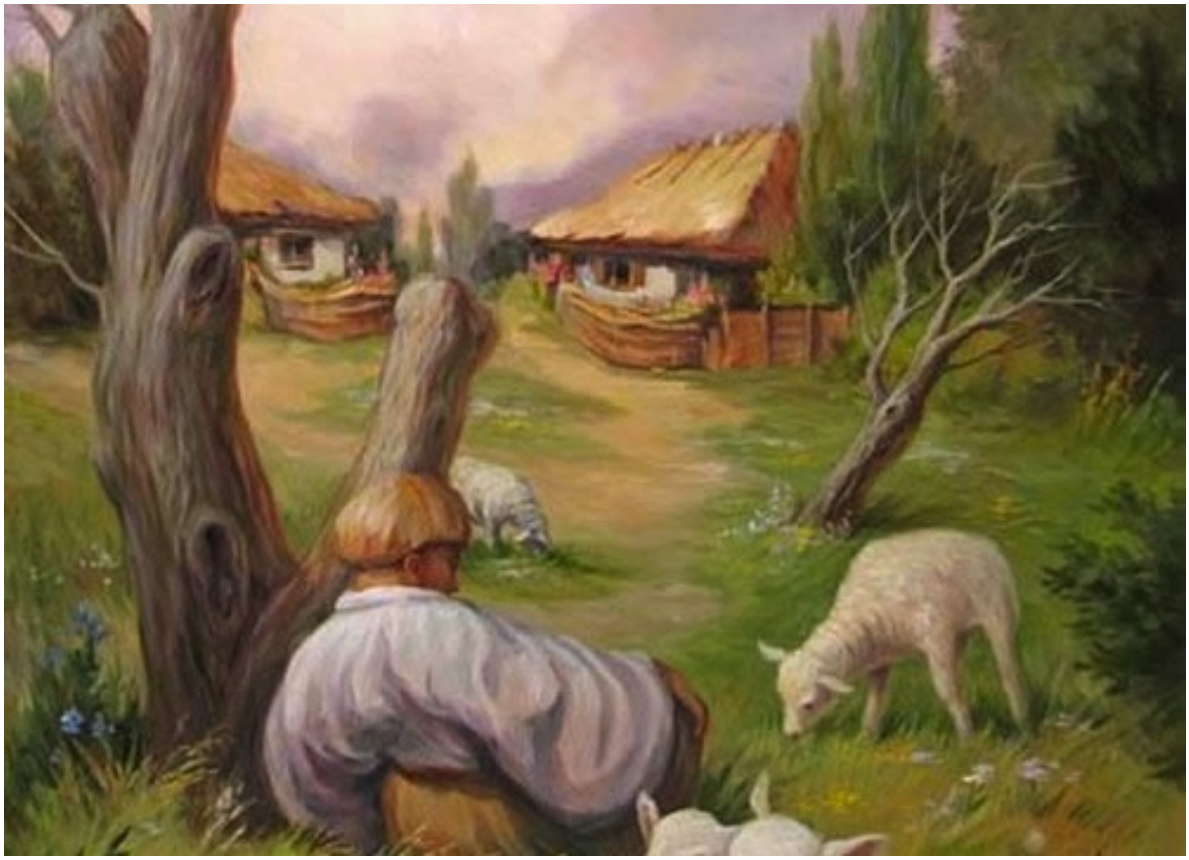

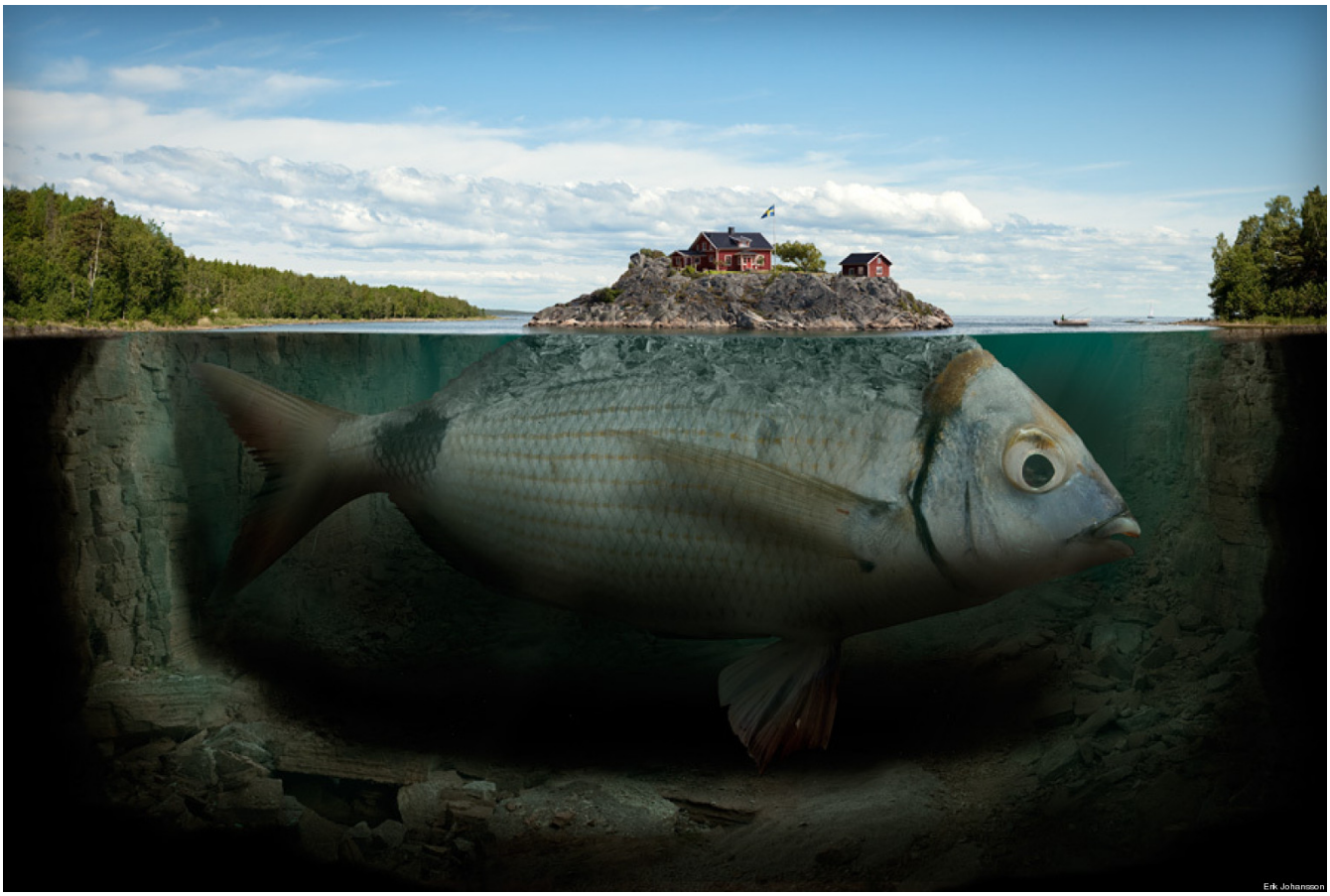
Erik Johansson

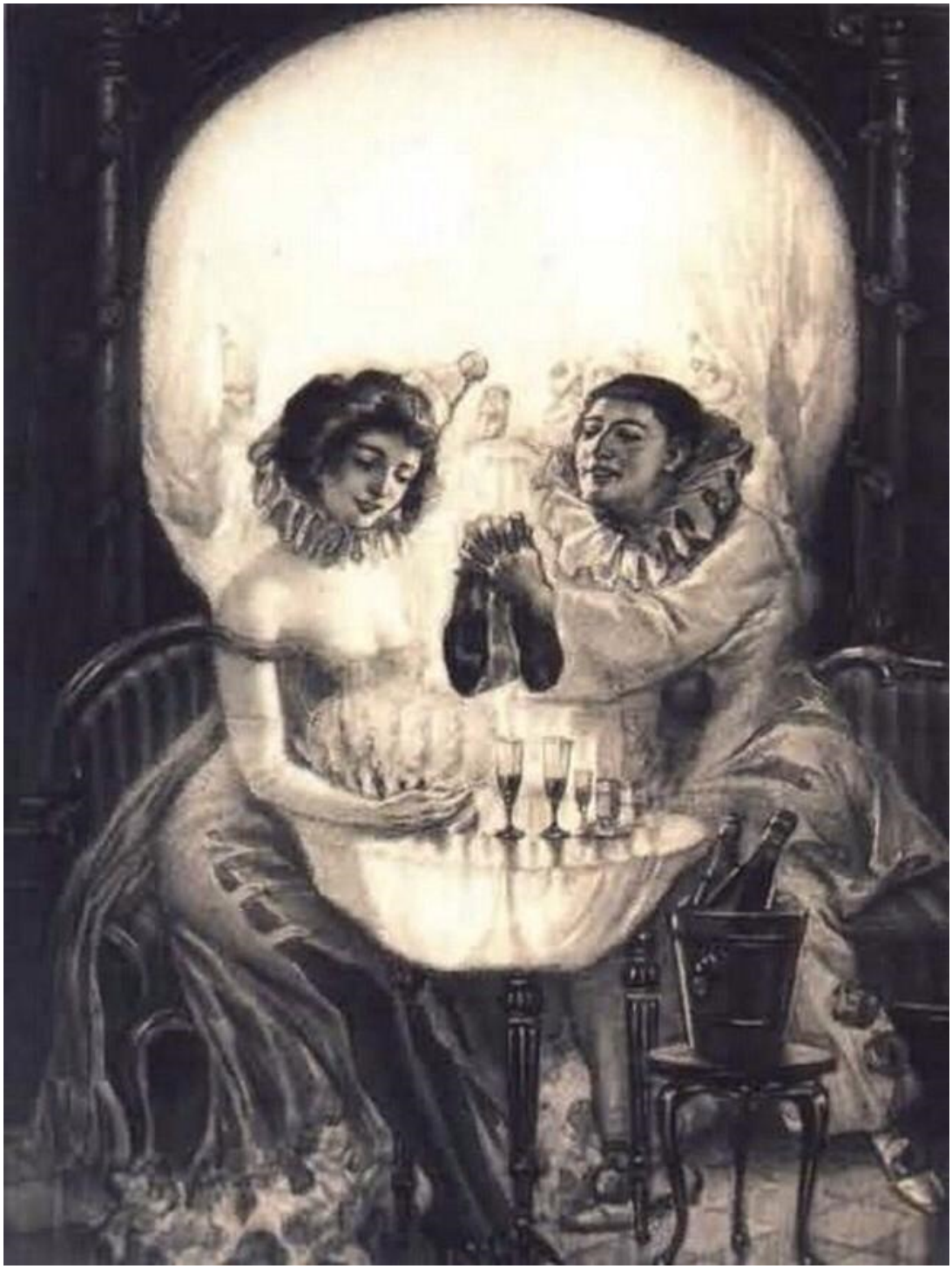

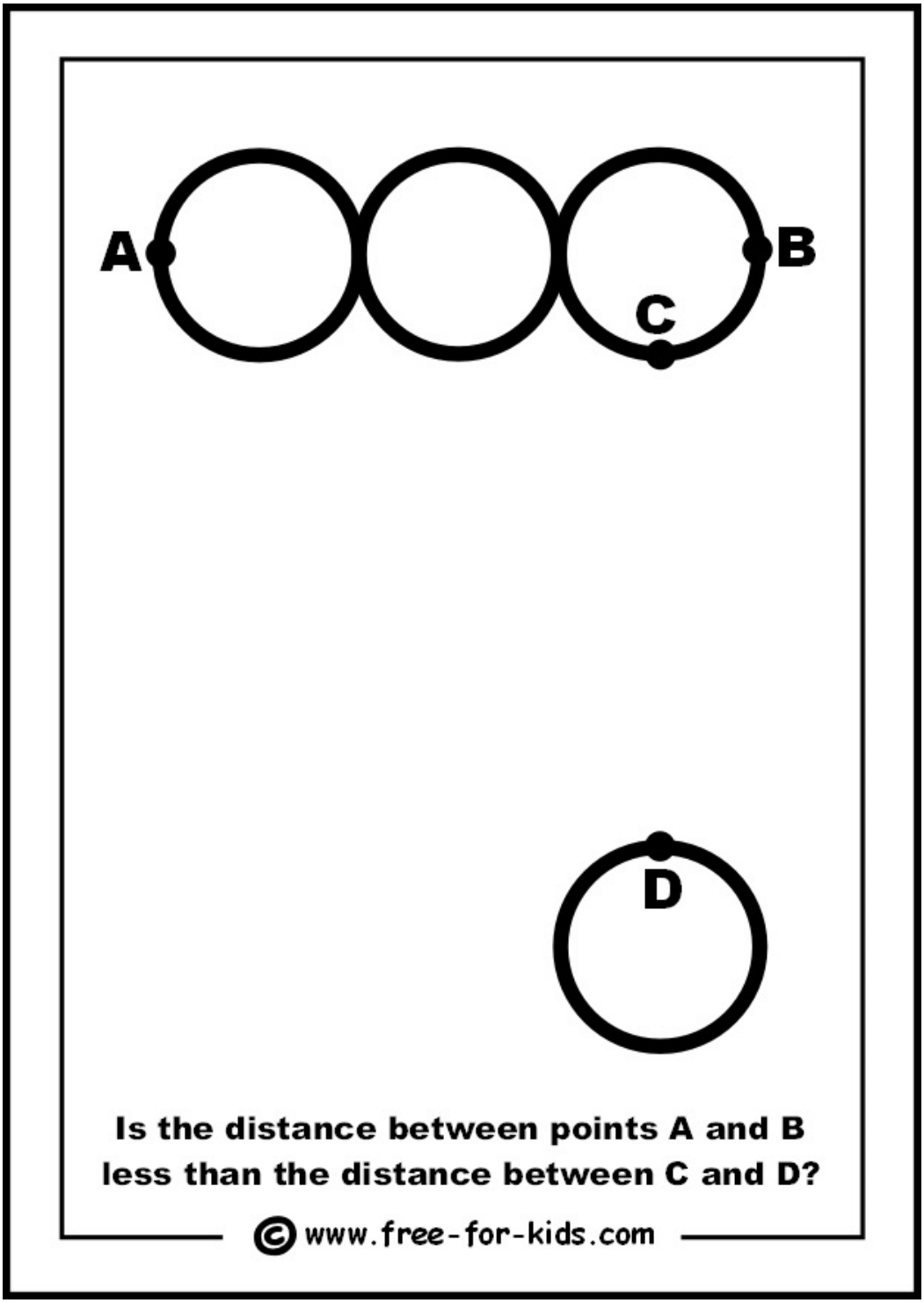
A
B
C
D

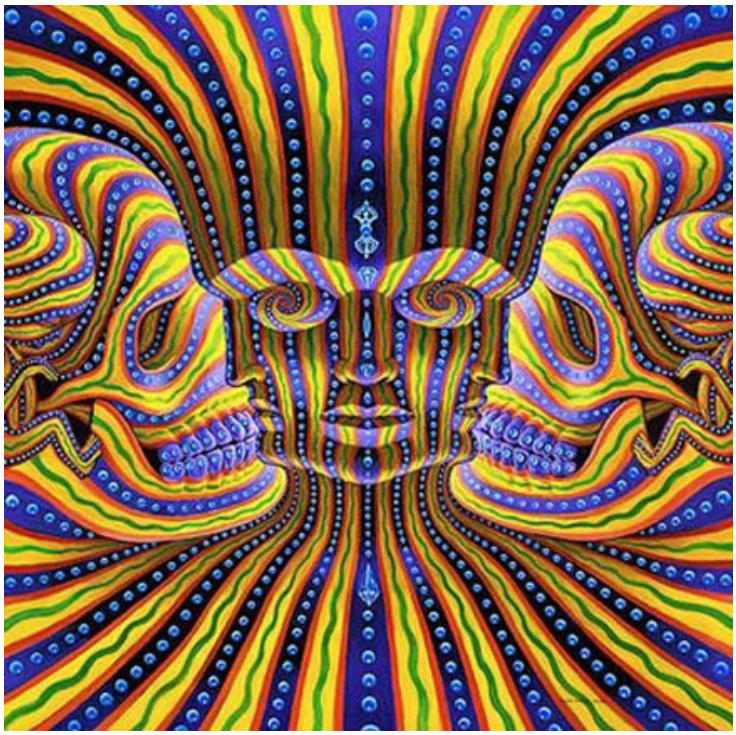

Is the distance between points A and B
less than the distance between C and D?
© www.free-for-kids.com